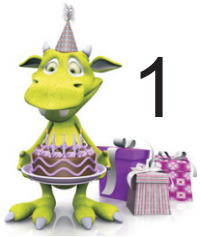

1

Wie viele Stücke sind es?

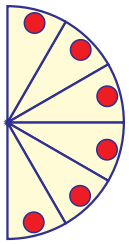

6

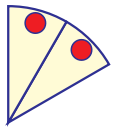

2

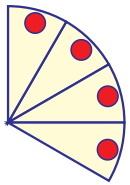

4

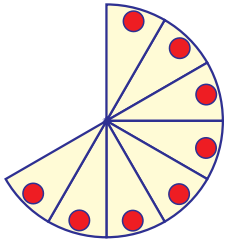

8

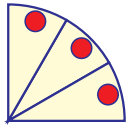

3

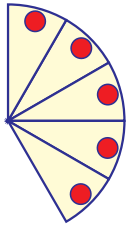

5

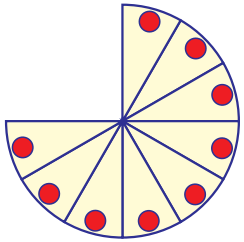

9

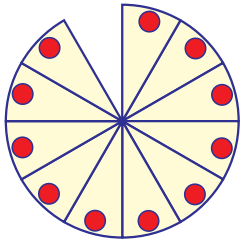

11

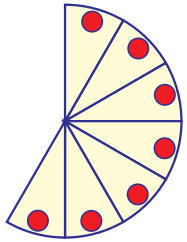

7

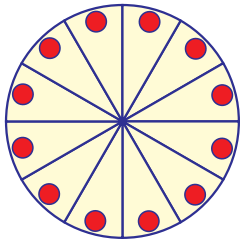

12

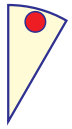

1

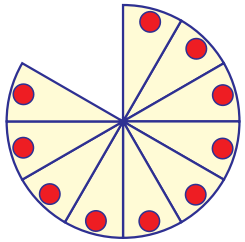

Achtung ! Letzte Karte auf Seite 5

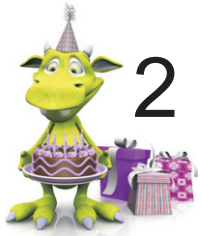

Bilder: © sarah5 by fotolia.de

2

Wie viele Stücke sind es?

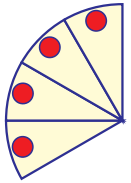

4

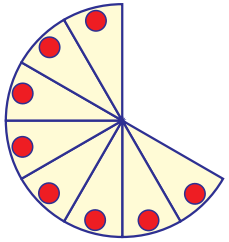

8

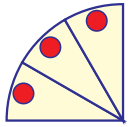

3

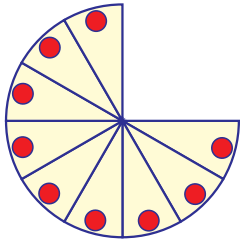

9

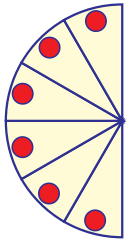

6

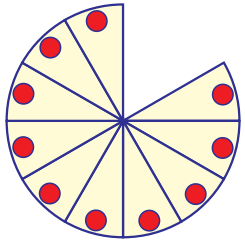

10

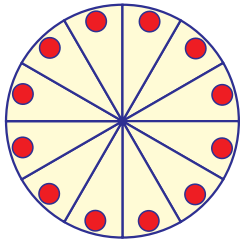

12

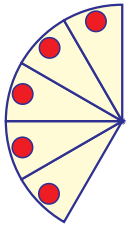

5

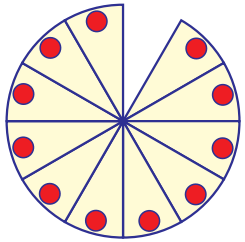

11

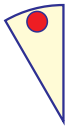

1

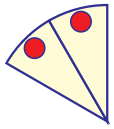

2

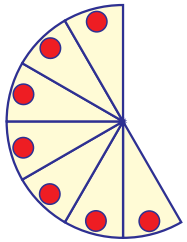

Achtung ! Letzte Karte auf Seite 5

www. mathemonsterchen.de Bilder: © sarah5 by fotolia.de

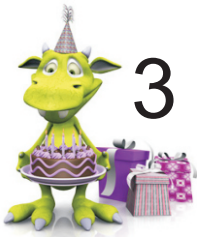

3

Wie viele Stücke sind es?

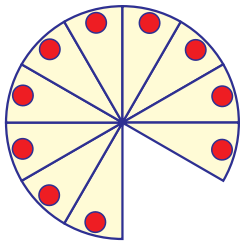

10

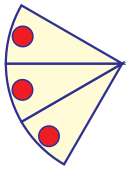

3

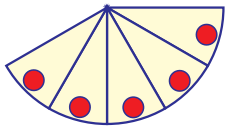

5

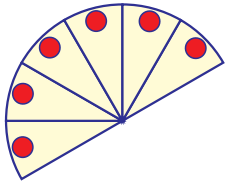

6

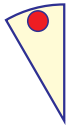

1

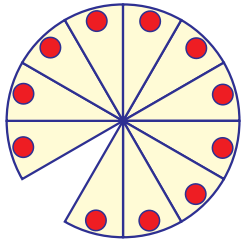

11

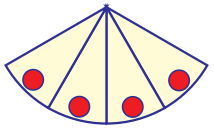

4

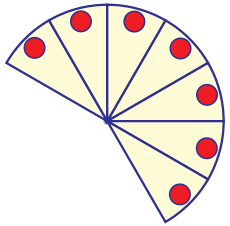

7

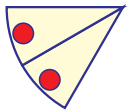

2

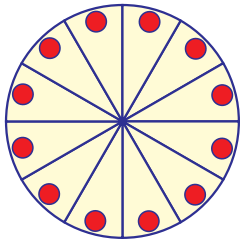

12

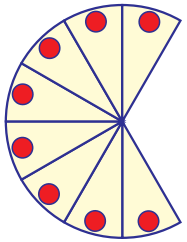

8

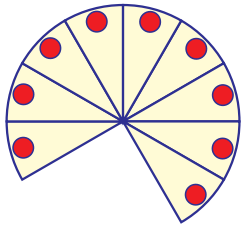

Achtung ! Letzte Karte auf Seite 5

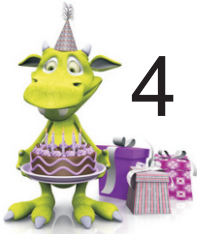

Bilder: © sarah5 by fotolia.de

4

Wie viele Stücke sind es?

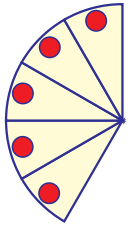

5

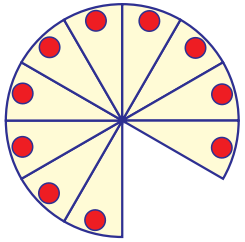

10

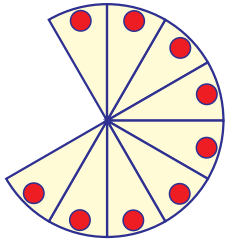

9

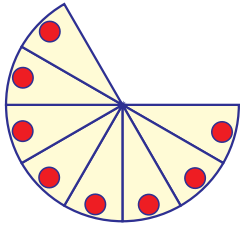

8

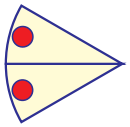

2

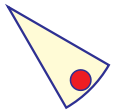

1

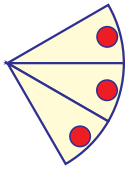

3

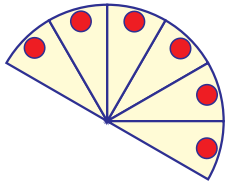

6

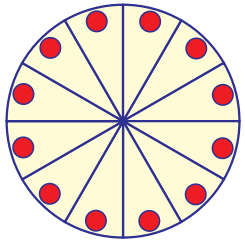

12

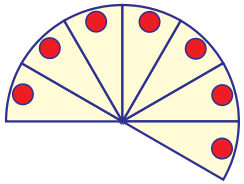

7

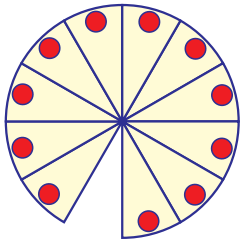

11

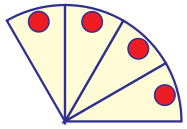

Achtung ! Letzte Karte auf Seite 5

www. mathemonsterchen.de Bilder: © sarah5 by fotolia.de

10	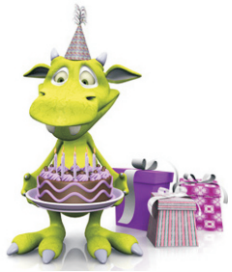
7	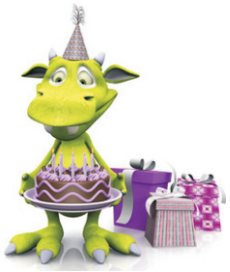
9	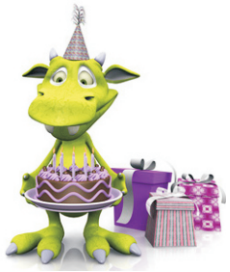
4	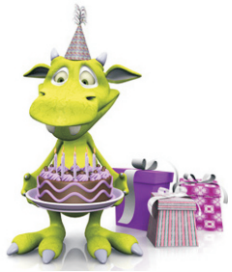

www. mathemonsterchen.de Bilder: © sarah5 by fotolia.de